MY SCHOOL

Circle the senses they are using.

	sense
James is eating an ice cream.	
Sarah can hear her cat meowing.	
Alice is smelling some perfume.	
The baby is playing with a soft teddy.	
Rachel is reading a comic book.	

Match the activities to the places.

library	study maths and science
classroom	play football
playground	read a book

Read.

Classroom rules

In my class, there are some rules. Our teacher has pictures of the rules on the wall.
We stand in line outside the classroom before we start. We knock on the door if we arrive late. We do not shout in class and we listen to the teacher and our classmates. We put our hands up when we want to say something. We keep our classroom clean and tidy. We put rubbish in the bin. We have a special bin for paper and we recycle it.

Tick the correct behaviour.

stand in line ☐ shout and talk in class ☐ listen to your classmates ☐

Complete the table.

My class	
What is the name of your teacher?	
How many people are there in your class?	
What is your favourite subject?	
What is your favourite game or sport?	

UNIT 1: THE HUMAN BODY

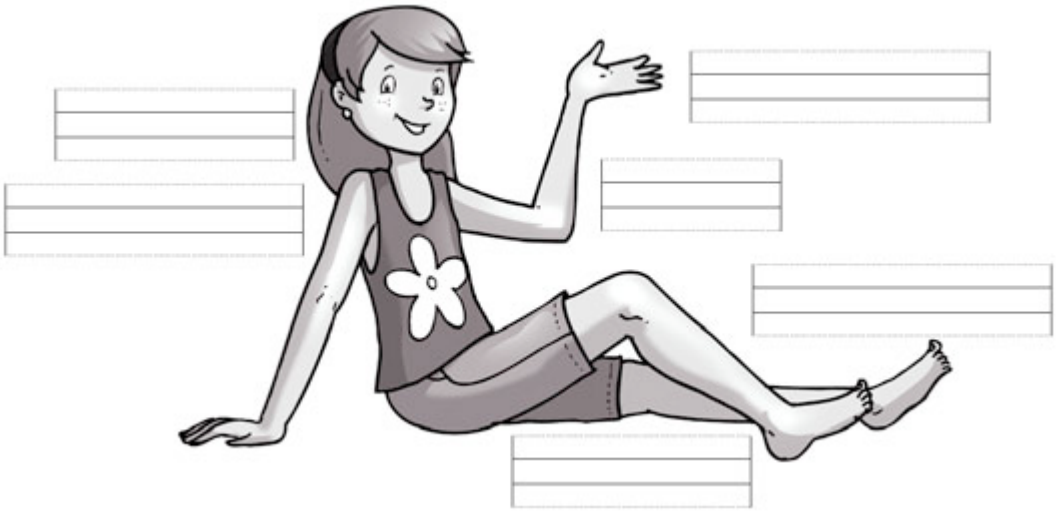

Circle the joints and write the words. Match.

Shoulder	Knee	Hip	Wrist	Elbow	Ankle

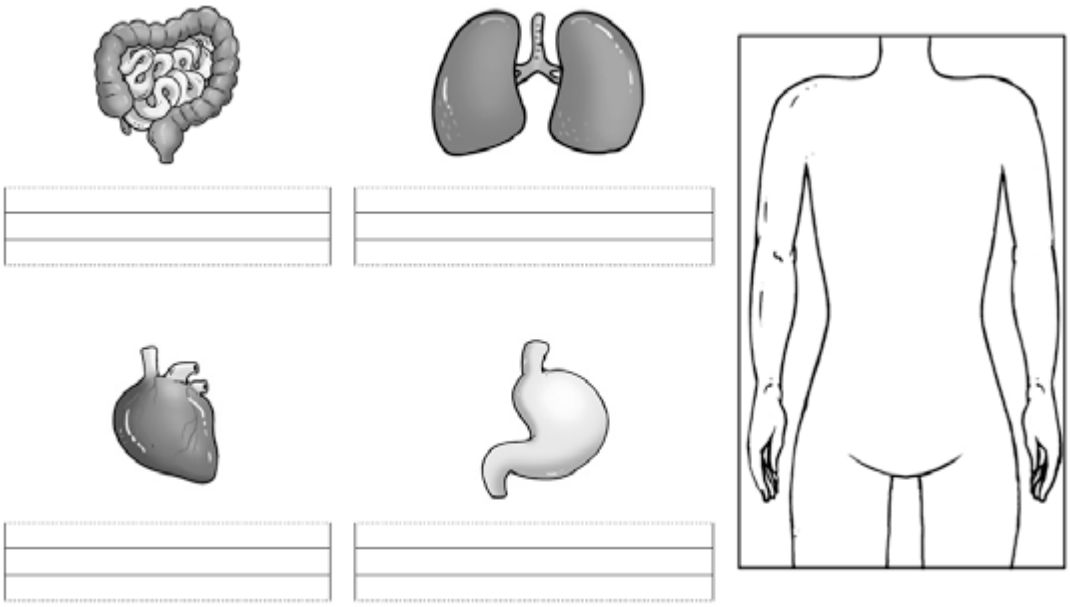

Write the names of the organs and draw them in the correct place.

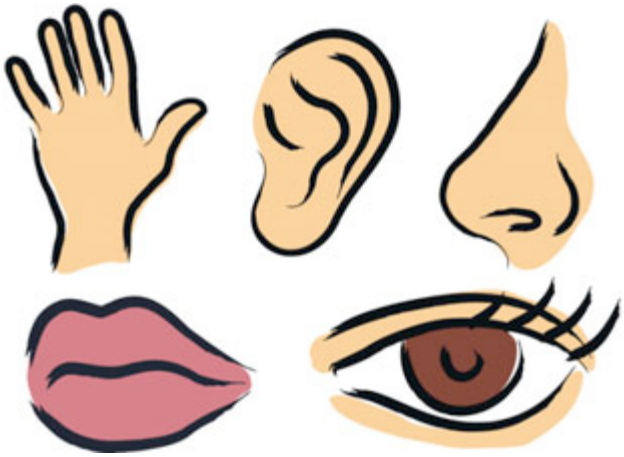

❖ Which organ do we use for each sense? Write and match.

Ears	Skin	Eyes	Tongue	Nose

I can hear with my _____.

I can see with my _____.

I can smell with my _____.

I can taste with my _____.

I can touch with my _____.

UNIT 2: FOOD

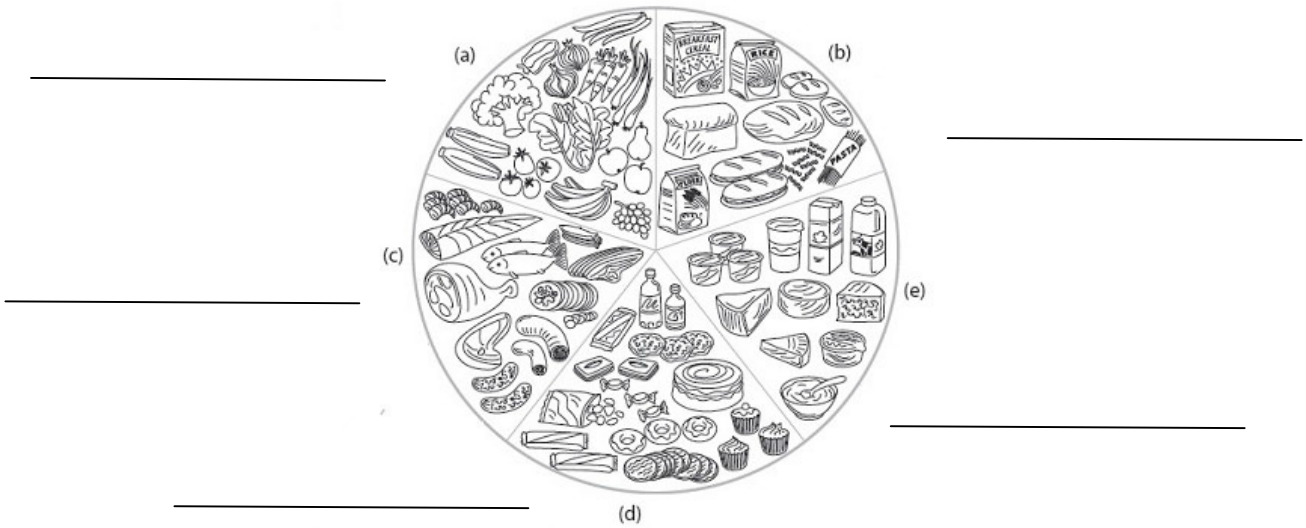

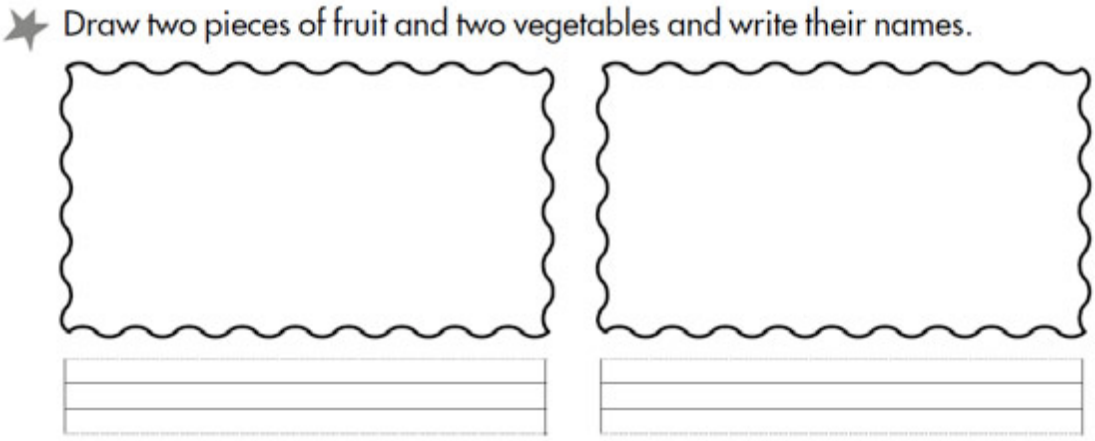

❖ Write the food groups in the correct place.

Bread and cereals	Fruit and vegetables	Meat and fish	Milk and dairy	Sugary foods

UNIT 3: ANIMALS

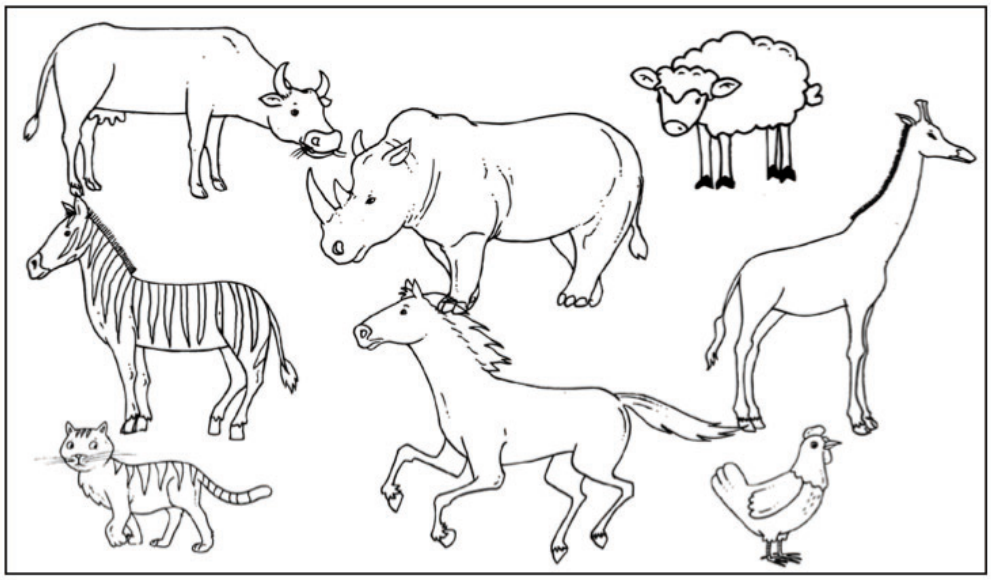

Colour the viviparous animals.

Circle the mammals and cross out the oviparous animals.

dog - duck - dolphin - elephant - rabbit - hen

Are the sentences true (T) or false (F)?

Eagles are viviparous animals. ☐

Oviparous animals are born from eggs. ☐

Cows are mammals. ☐

Oviparous animals drink their mothers' milk. ☐

Vertebrate animals have a S K _ L _ T _ N and a B _ C K B _ N _

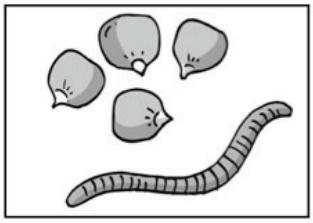

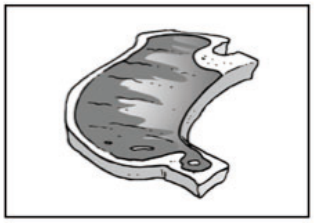

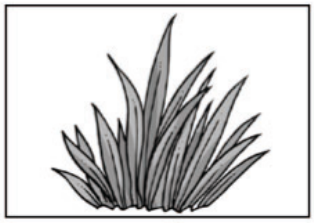

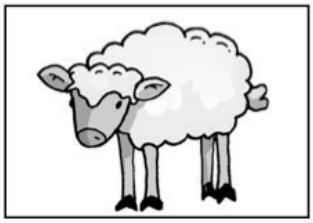

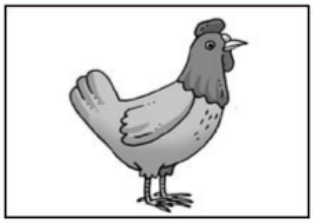

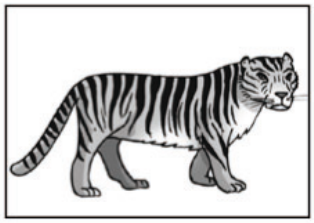

Match the animals to the food they eat.

UNIT 4: MORE ANIMALS

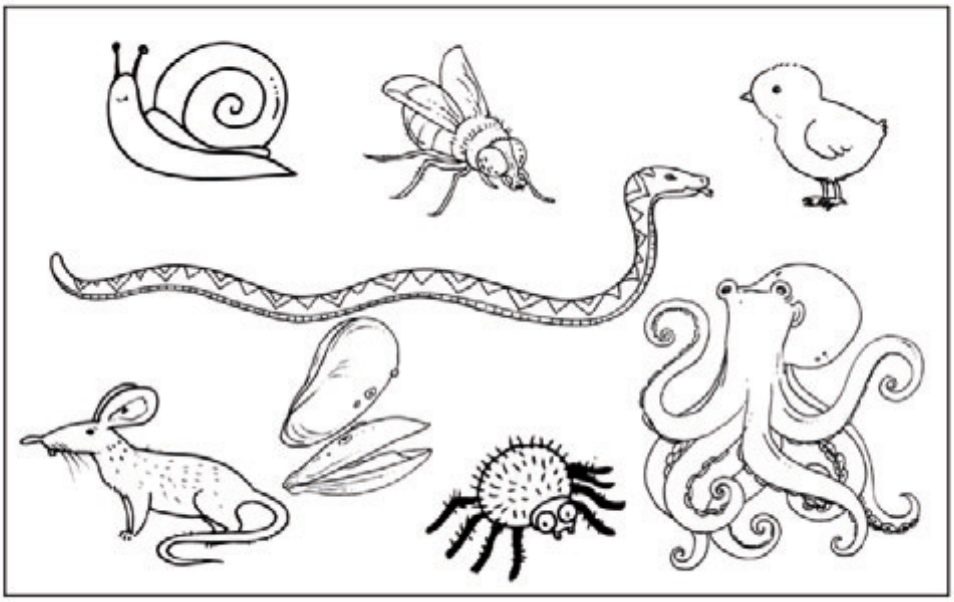

Colour the invertebrate animals.

Read.

A bird that cannot fly

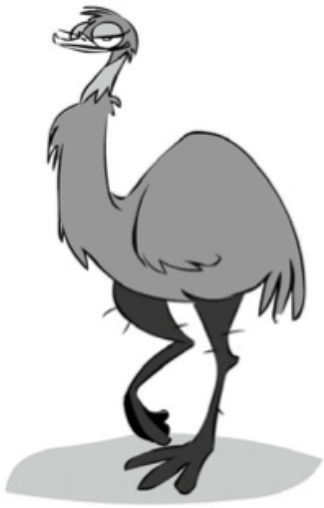

An emu is a bird that lives in Australia. It is the largest bird in Australia. Emus can be 2 metres tall and weigh 60 kilograms.
Emus cannot fly. They walk and run and they can swim too! Emus have feathers, long necks, sharp beaks, long legs and three toes.
They are omnivores. They eat plants and insects.
Emus are oviparous animals. The baby birds are born from eggs. A baby emu is called a chick.

Answer the questions.

Where do emus live? _____

How do emus move? _____

What do they look like? _____

What do emus eat? _____

Circle the words related to birds.

feathers	fur	four feet
beaks	lungs	gills

UNIT 5: PLANT LIFE

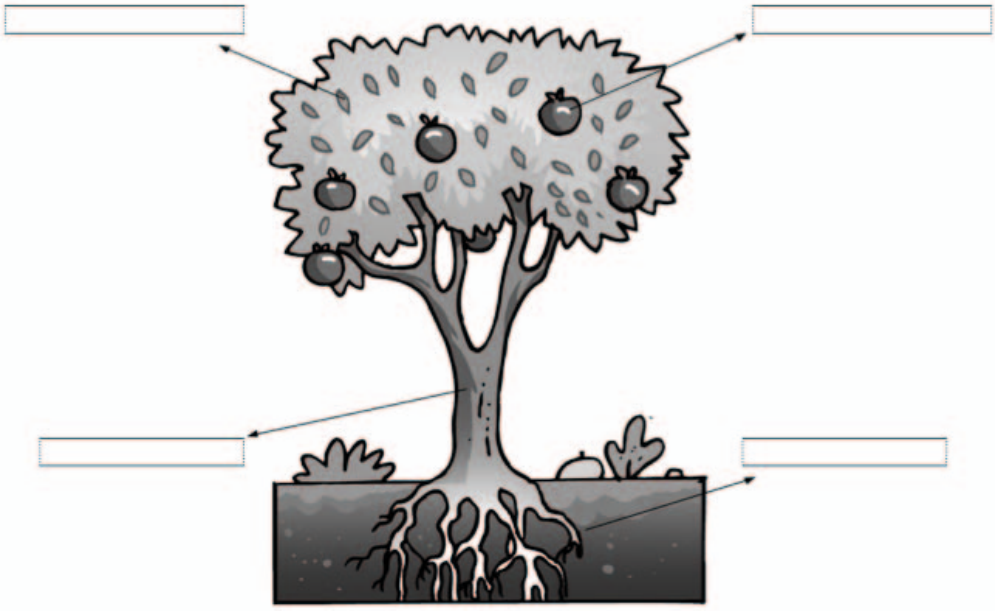

Write the parts of the tree.

Leaves	Stem	Roots	fruit

Are the sentences true (T) or false (F)?

Evergreen trees lose their leaves in autumn. ☐

Grass is thick and hard. ☐

Plants get air and sunlight through their leaves. ☐

Stamens contain pollen. ☐

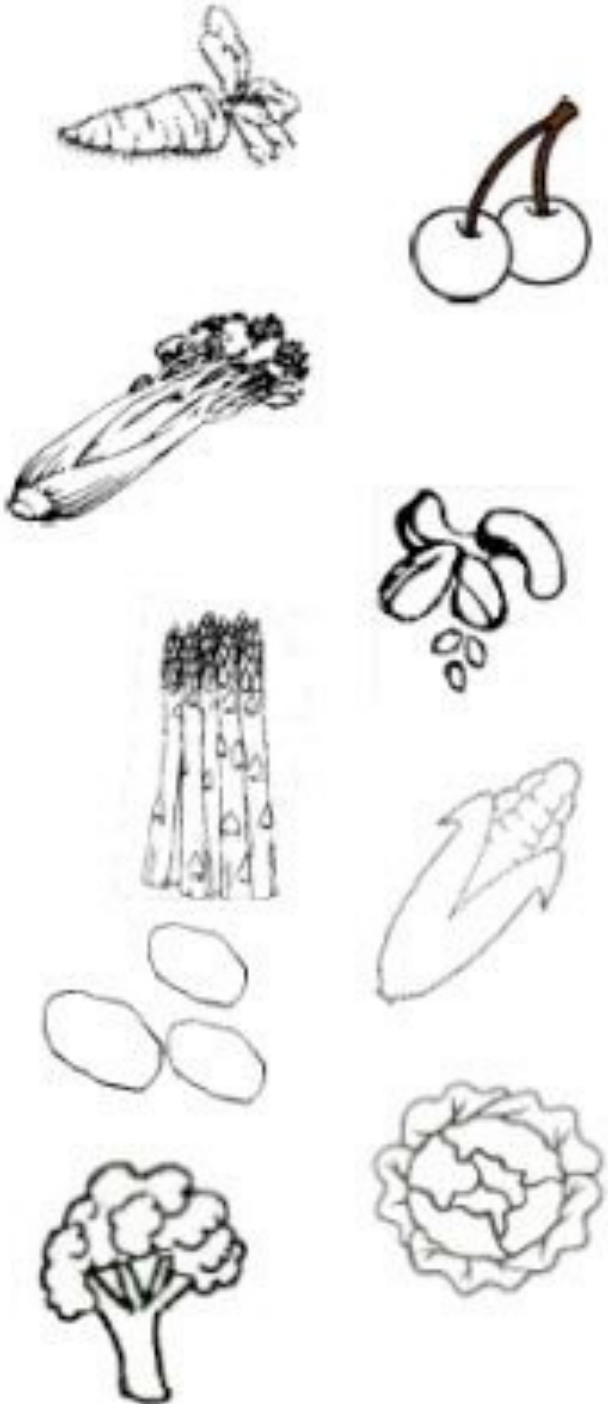

Draw lines showing which plant part the picture is:

Roots

Stems

Flowers

Seeds

Leaves

UNIT 6: WATER, LAND AND AIR

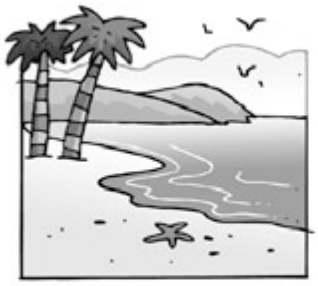

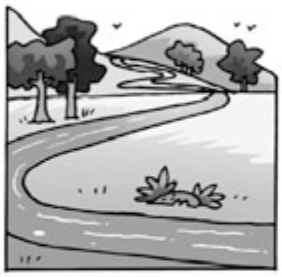

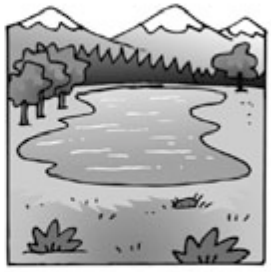

Write *saltwater* or *freshwater*.

Water in oceans, lakes and rivers is called _____

Water in caves and rocks is called _____

Be careful! Not all water is _____

Colour the pictures and put the water cycle in order. Use numbers 1-4.

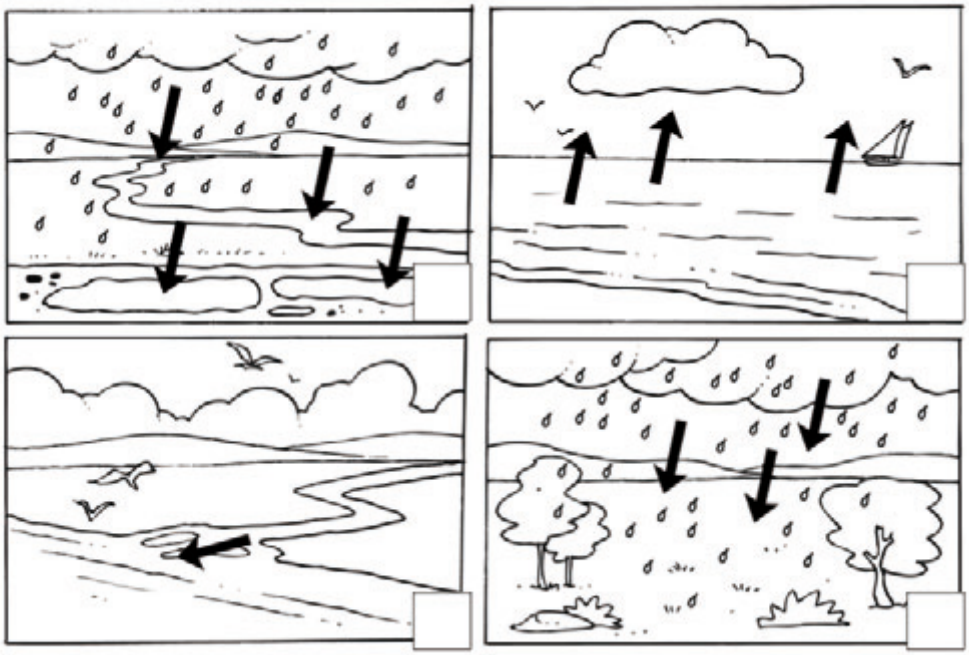

❖ Label and colour the water cycle.

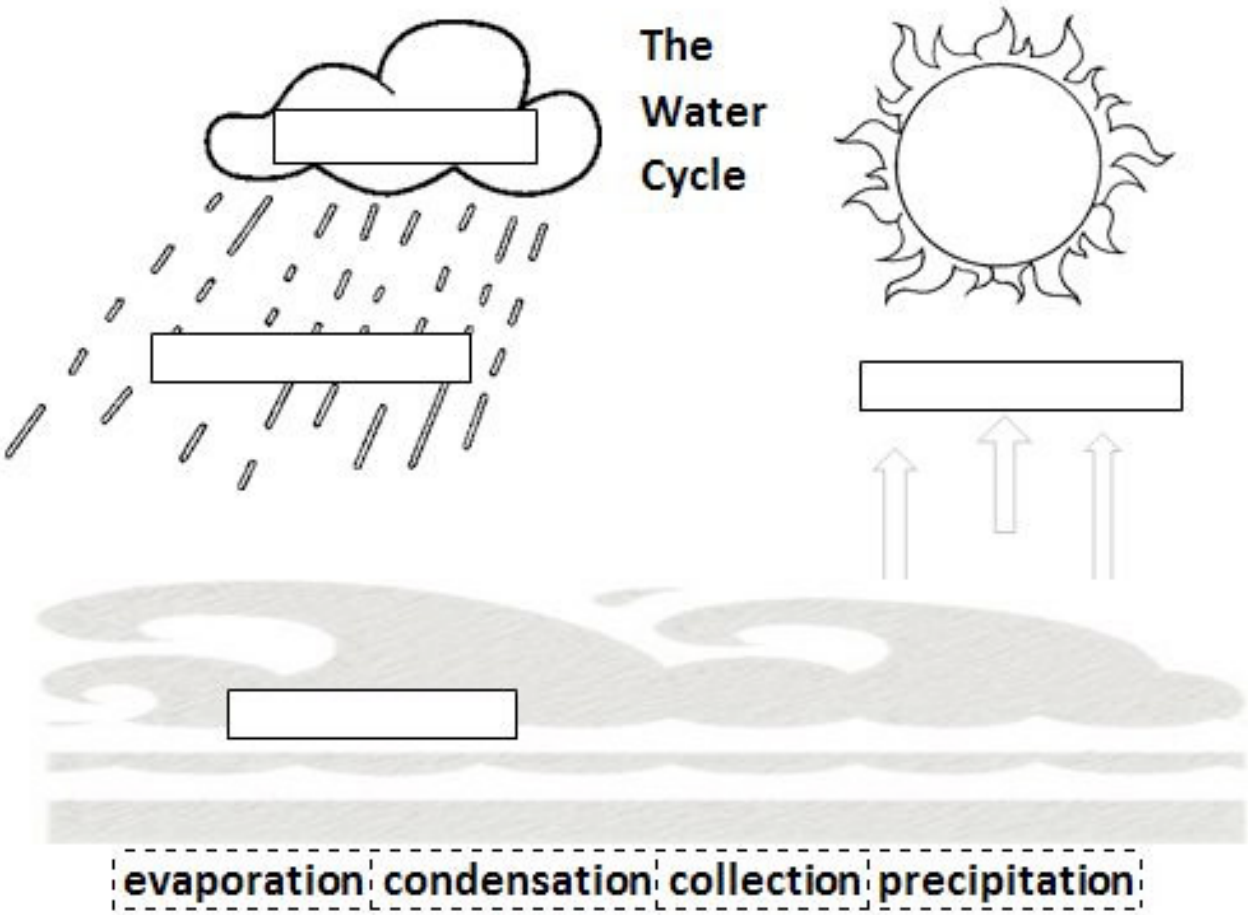

UNIT 7: THE SUN

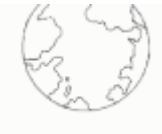

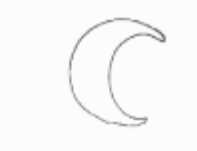

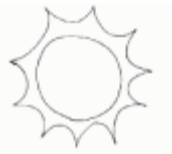

❖ Colour, label and match.

Moon	Sun	Earth

_____ _____ _____

Complete the sentences.

Rock	Eight	Gas

The Sun is made of _____.

The Moon is made of _____.

There are _____ planets.

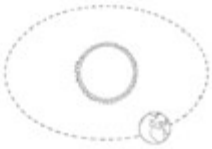

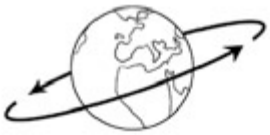

Look at the pictures and complete the sentences with the words.

the Sun – 365 – 24 - its axis

It takes _____ days for the Earth to move around _____.

It takes _____ hours for the Earth to rotate around _____.

UNIT 8: THE CITY

❖ Match the names.

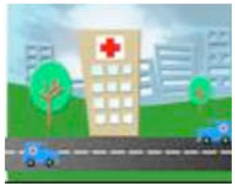

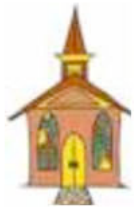

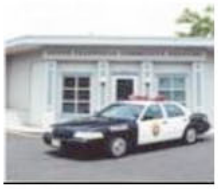

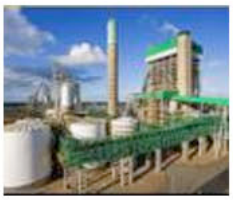

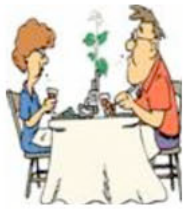

_____ _____ _____ _____ _____

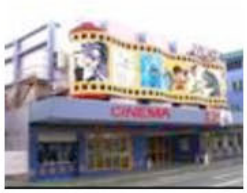

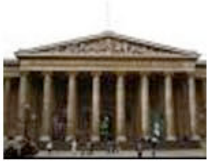

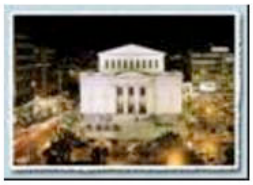

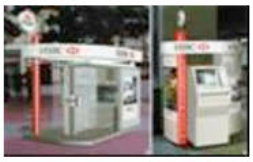

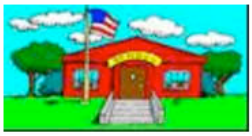

_____ _____ _____ _____ _____

MUSEUM	THEATRE	SCHOOL	BANK	CINEMA
CHURCH	HOSPITAL	FACTORY	RESTAURANT	POLICE STATION

UNIT 9: MATERIALS

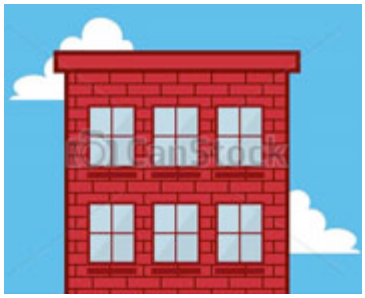

❖ Read the text and fill in the gaps.

_____ are made of _____ because glass is _____.

_____ are made of _____ because bricks are _____.

HOUSES	GLASS	RIGID
WINDOWS	TRANSPARENT	BRICKS

❖ Classify the materials.

Wood	Plastic	Wool	Leather	Bricks	Cotton	Glass	paper

Natural		**Manufactured**	

❖ Circle the correct word.

A natural material is made by ***people /nature.***

A manufactured material is made by ***people/nature.***

UNIT 10: FORCES

Draw the actions.

pull	push	squeeze

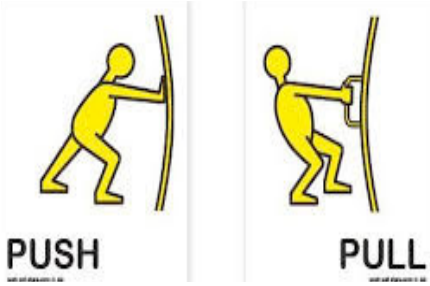

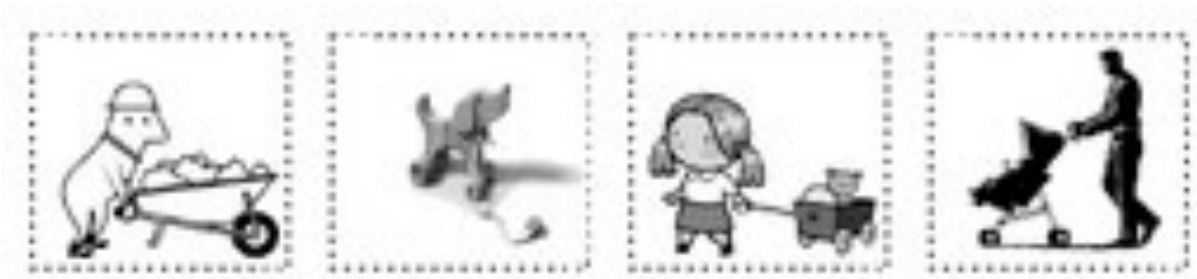

* Identify the action and write it down.

_____ _____ _____ _____

Some sounds give us information and some give us warning.

❖ Complete the sentences.

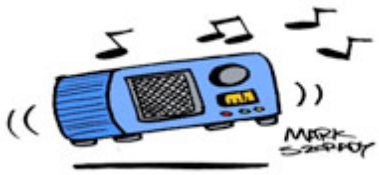	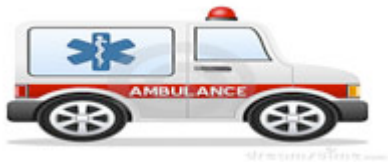
A radio	An ambulance

_____ give us warning.

_____ give us information.

UNIT 11: ELECRICITY

Mains Electricity or Batteries

Not all the things below are powered by mains electricity. Some are powered by batteries. Label each picture with 'mains' or 'batteries'.

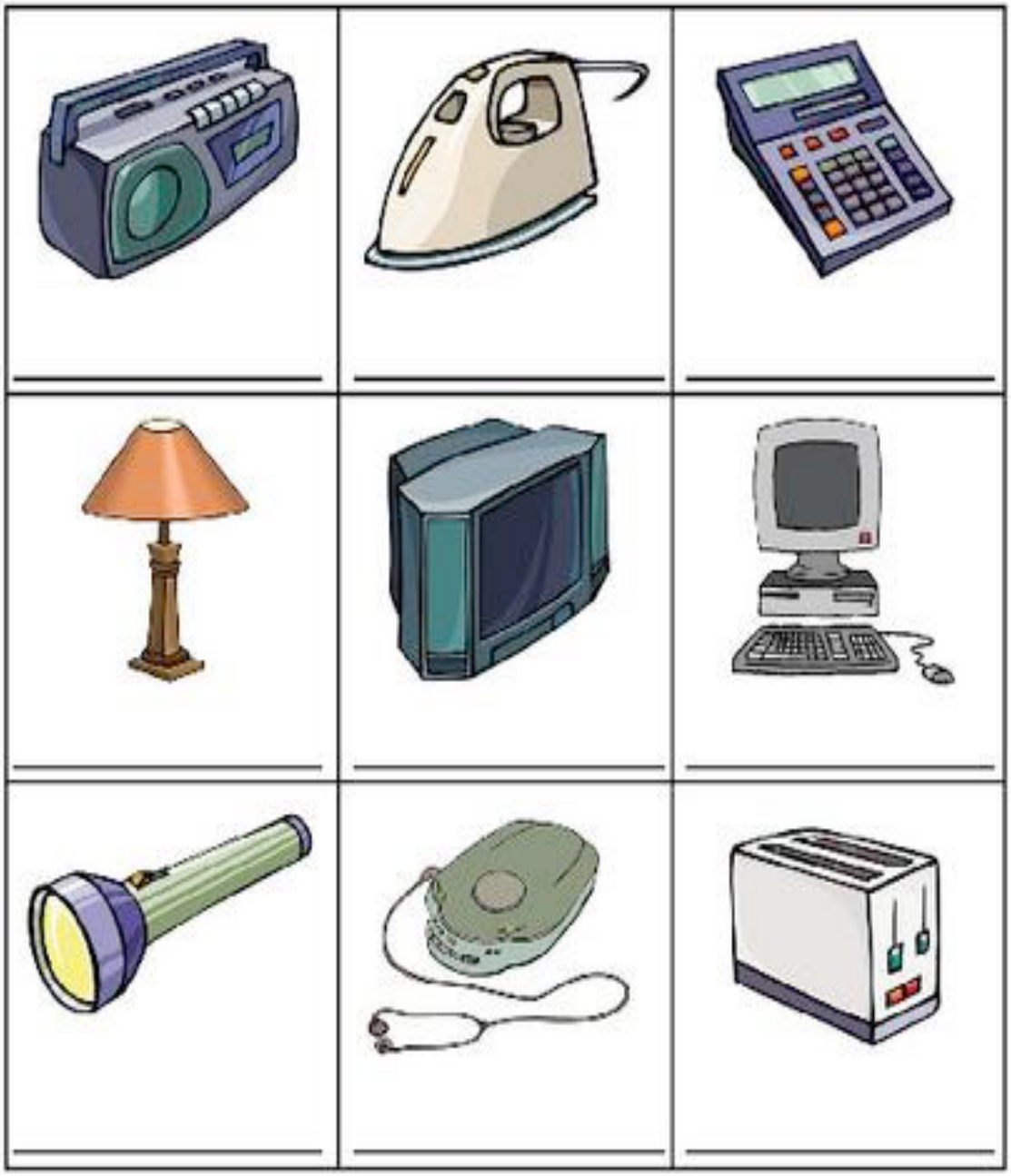

❖Label the different parts of a computer.

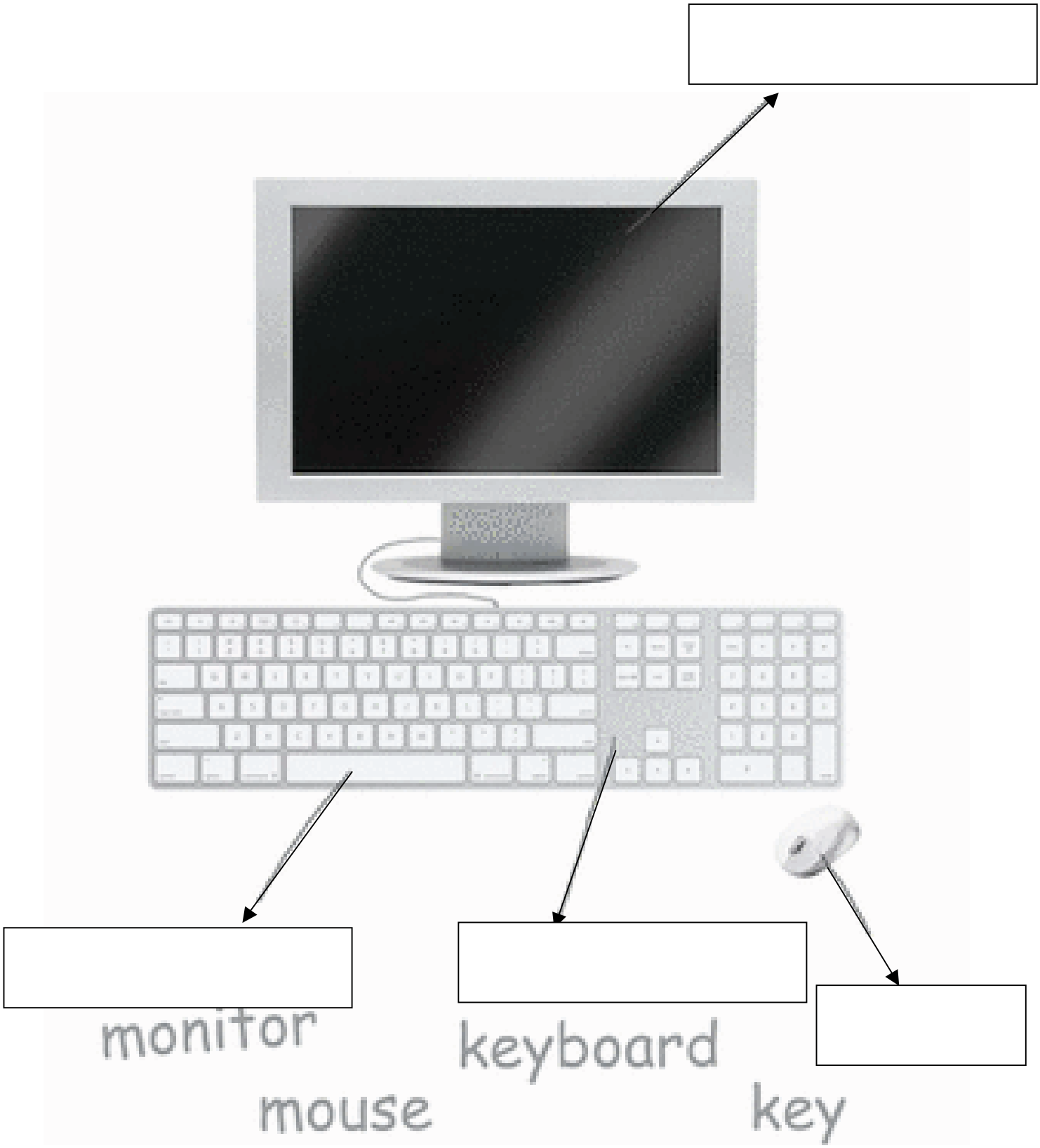